Coordinate Grids Name:

1.

X	Y
0	
1	
2	

$y = x + 1$

2.

X	Y
0	
1	
2	

$y = -1x + 1$

3.

X	Y
0	
1	
2	

$y = 2x - 4$

4.

X	Y
-1	
0	
1	

$y = -2x - 1$

5.

X	Y
-1	
0	
1	

$y = 3x + 1$

6.

X	Y
-1	
0	
1	

$y = 4x + 1$

7.

X	Y

$y = x + 2$

8.

X	Y

$y = -4x - 1$

9.

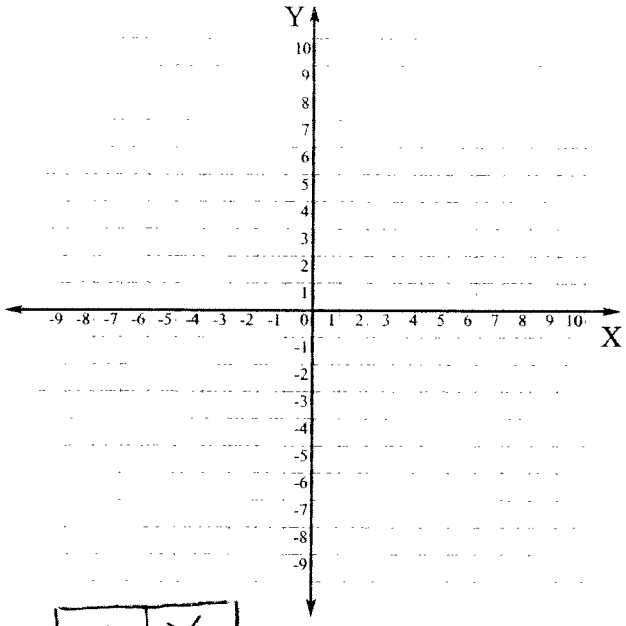

X	Y

$y = \frac{1}{2}x$

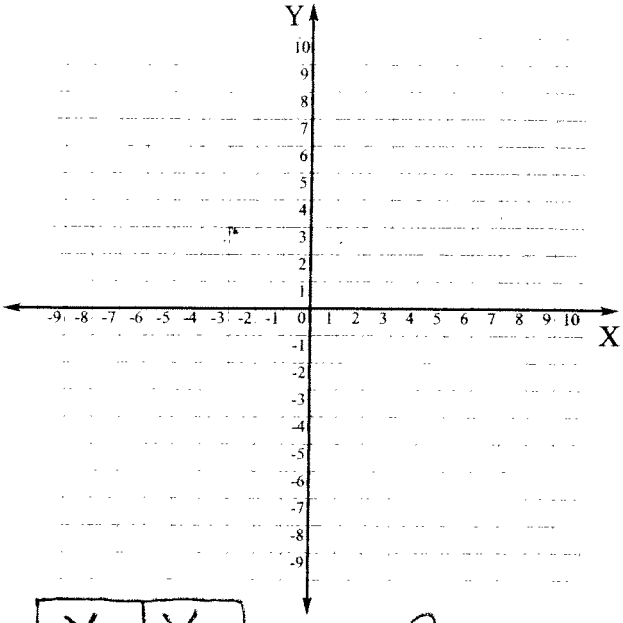

X	Y

$y = -1x - 8$

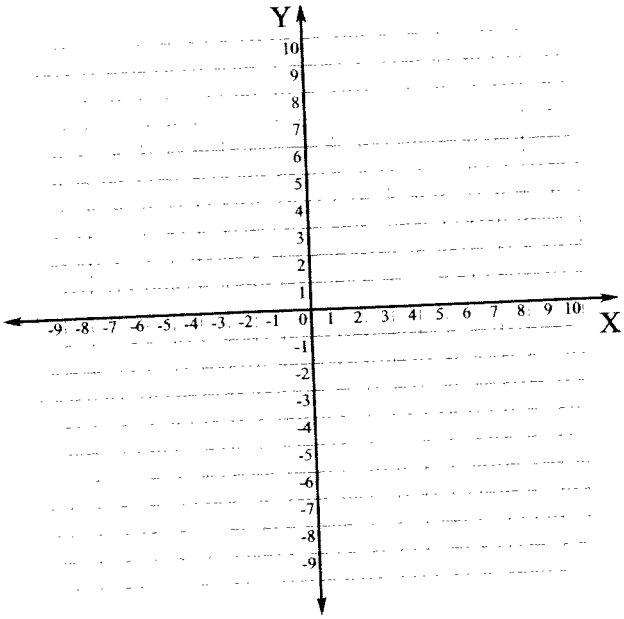

X	Y

$y = 2x + 7$

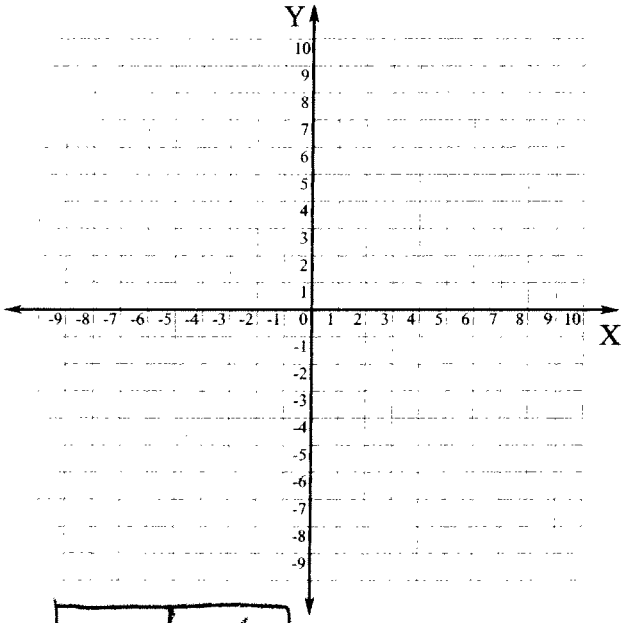

X	Y

$y =$

X	Y

$y =$